Séance 101 Les nombres de 70 à 100

1 Observe l'exemple puis complète.

Exemple

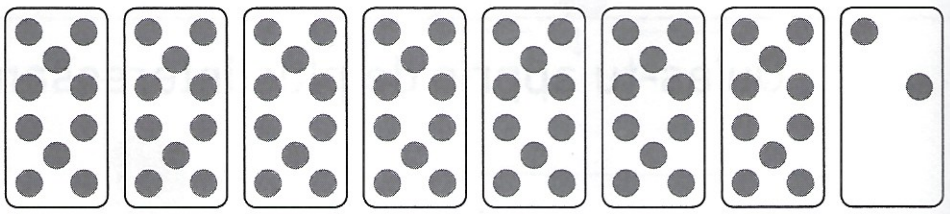

72

soixante-douze

a)

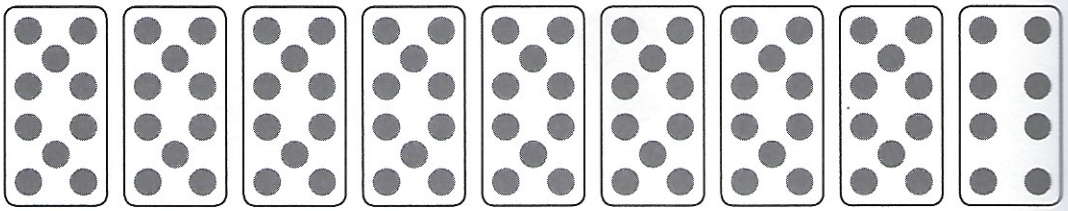

b)

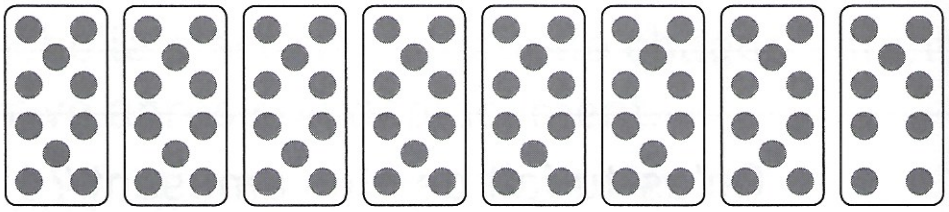

c)

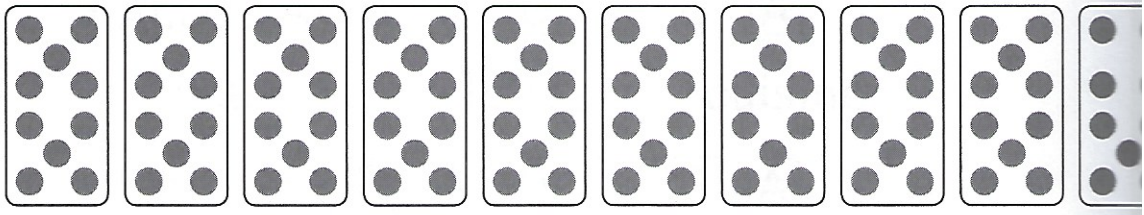

2 **a)** Quel nombre vaut 10 de moins que 99 ?

b) Quel nombre vaut 1 de plus que 99 ?

3 Complète les familles de nombres.

a)

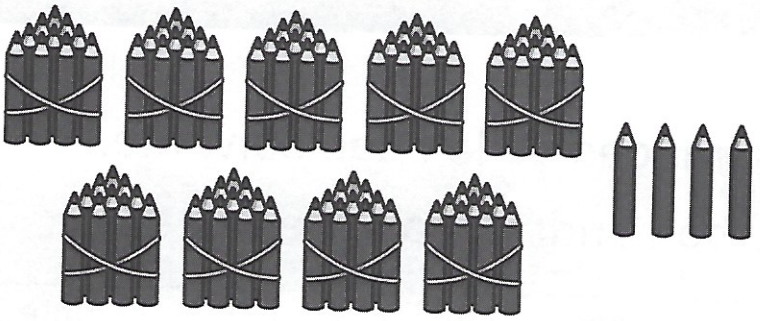

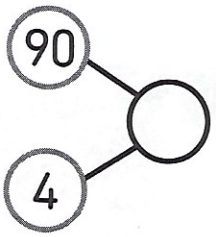

b)

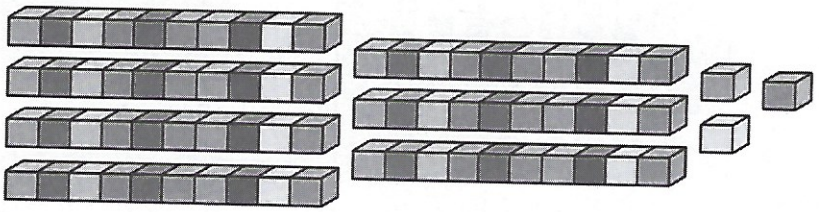

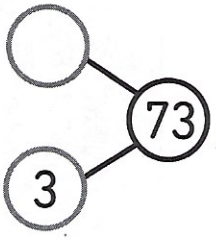

c)

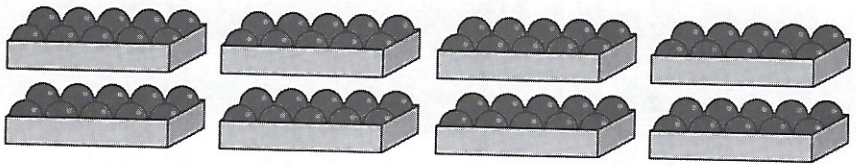

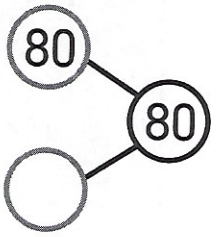

4 Relie.

70	soixante-dix-neuf	4 groupes de 20	1 de plus que 99	90 et 2
80	70 et 9	quatre-vingt-douze	1 de plus que 69	100